Trend Task: Cows and Sheep

Approach:	Station	Year:	8
Focus:	Interpreting graphs		
Resources:	2 graphs in work book		

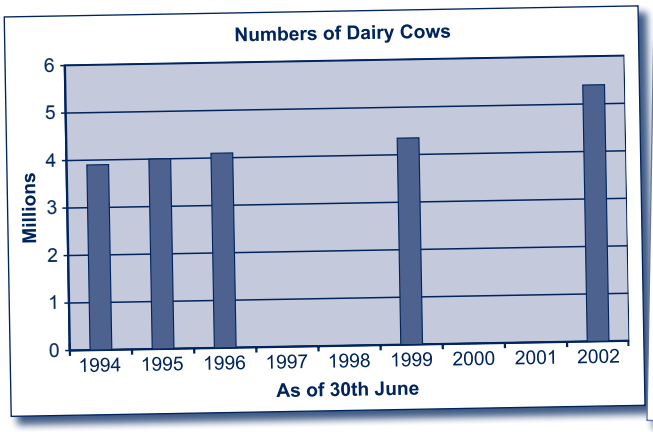

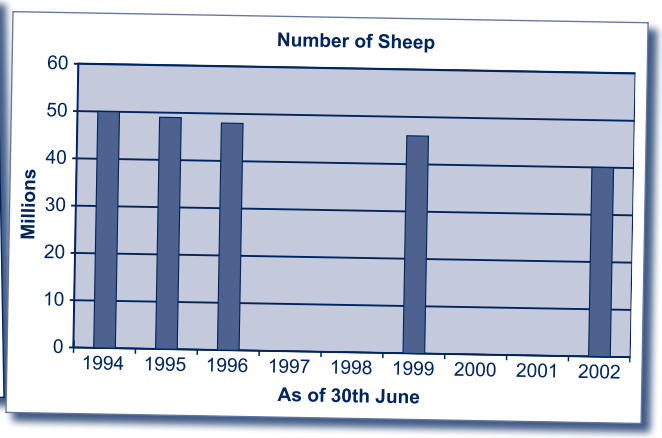

Questions / instructions:

Look at this graph carefully *[Numbers of Dairy Cows]*.

		% response 2007 ('03) year 8
1. Write three facts about dairy cows in New Zealand.	3 correct facts	24 (21)
	2 correct facts	26 (35)
	1 correct fact	23 (20)
	identified that graph shows no cows in some years	23 (26)

Now look at the Cows graph and the Sheep graph.

2. How has farming in New Zealand changed between 1994 and 2002?		
	used both graphs and recorded a change over time *(cows increased **and** sheep decreased)*	22 (31)
	used one graph and recorded a change over time *(cows increased **or** sheep decreased)*	41 (37)
	response included an incorrect interpretation	20 (19)
Total score:	6	11 (14)
	5	20 (23)
	4	14 (15)
	3	22 (21)
	0–2	33 (27)

Subgroup Analyses:

Year 8

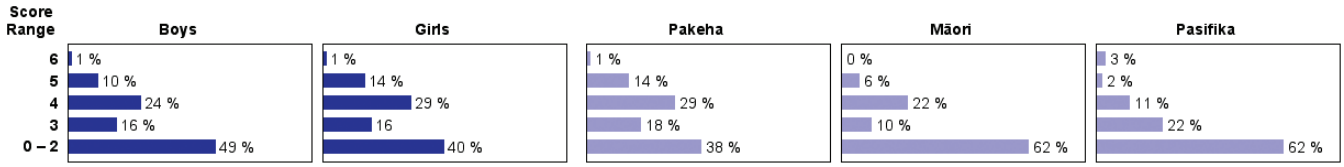

Commentary:

Many year 8 students had some difficulty in interpreting bar graphs where there were gaps in the graph. Performance declined slightly from 2003 to 2007. Pasifika students, in particular, had little success with this task.